INTERNATIONAL INDIAN SCHOOL, DAMMAM
UPPER PRIMARY SECTIONS
ANNUAL EXAM - REVISION WORKSHEET (2023-24)

CLASS: IV **SUBJECT – EVS**

NAME- _____ SECTION - _____ ROLL NO - _____

LESSON – 1 PARTS OF OUR BODY

A. Put a tick (✓) on the correct option

1. It is an external organ of the body.
(a) Stomach (b) Eyes (c) Kidney

2. Human heart has _____chambers.
(a) 4 (b) 3 (c) 2

3. The _____appear blue in colour and have thin walls.
(a) Capillaries (b) Veins (c) Arteries

4. They are bean shaped organs
(a) Lungs (b) Kidneys (c) Heart

5. Human brain has a capacity to store _____ times as much information as Wikipedia.
(a) two (b) five (c) ten

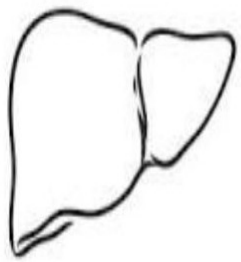

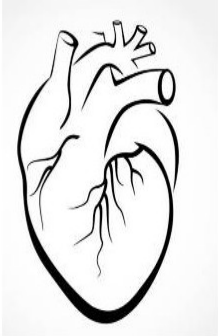

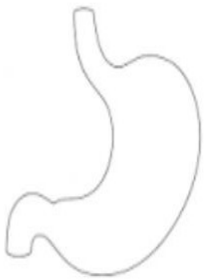

B. Name the organs.

_____ _____ _____

C. Choose the correct answer:

(a) If both Assertion (A) and Reason (R) are true and R is correct explanation of A.
(b) If both A & R are true but R is not the correct explanation of A
(c) A is true but R is false
(d) A is false and R is true

1. **Assertion (A):** The Doctor tell us not to have any junk food.
   Reason (R): Junk food is harmful for our body.
2. **Assertion (A):** Liver is important for blood clotting.
   Reason (R): A Liver is reddish brown organ.

CamScanner

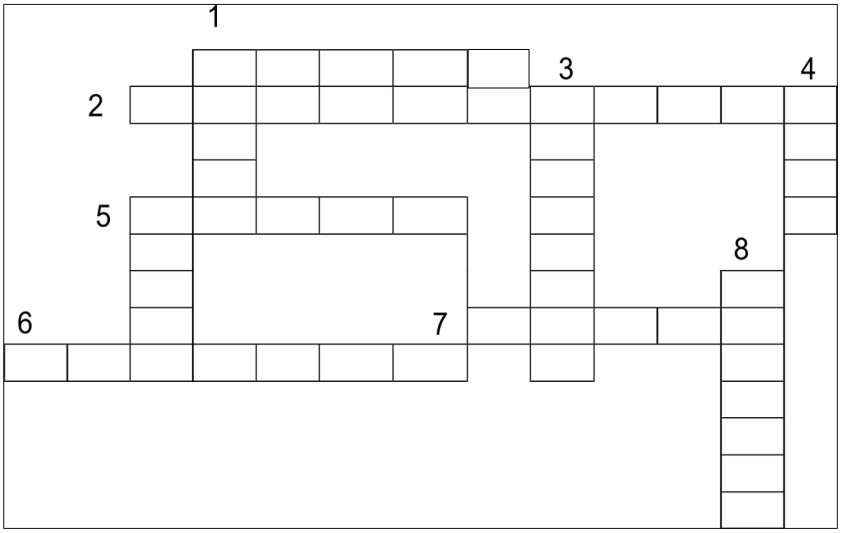

D. Complete the crossword given below:

Down

1. Largest gland of body- _____
3. Blood vessels carrying oxygen rich blood- _____
4. Organ used for smelling - _____
5. We donate _____to save someone's life
8. Pear shaped organ is _____

Across

1. Primary organ for respiration-_____
2. Process of blood flow - _____
5. _____ control all body functions.
6. Bean shaped organ- _____
7. _____ pumps blood in our body.

Lesson 5 – Clothes We Wear

I. Fill in the blanks

1. _____ are weaved or knitted together to form fabrics.
2. In spinning, raw fibre strands are twisted in machine to form _____.
3. _____ cotton is not only soft and comfortable to wear but also good for environment.
4. Gandhiji used _____ to spin cotton cloth (khadi).
5. In _____ we wear light colored cotton clothes.
6. Fibres that are made by man using chemicals are called _____ or _____ fibres.

II. Choose the correct answer

1. We wear thick woollen clothes to keep our body warm in _____ season.
   a) Humid b) Summer c) Winter
2. It is a natural fibre.
   a) Nylon b) Polyester c) Linen
3. It is the process of colouring the fabric.
   a) Dyeing b) Knitting c) Weaving
4. Ghaghra with Katchli are worn in the state of _____.
   a) Rajasthan b) Kerala c) Jammu and Kashmir
5. Various designs and patterns are formed on the fabric using _____.
   a) Screens b) Blocks c) Both a and b
6. We should wash woollen clothes with _____ detergents made especially for woollen clothes.
   a) strong b) liquid c) solid
7. Handkerchiefs are usually made up of _____ fibres as they absorb and dry up easily.
   a) cotton b) woollen c) polyester

CamScanner

III. State whether 'True' or 'False' and correct the false statement

1. Naphthalene balls and neem leaves provide protection to the woollen and silk clothes from pests and insects. _____

   _____

2. Men in Gujarat wear phiran and salwar. _____

   _____

3. A handloom is used to weave cloth manually without using electric power. _____

   _____

4. During summer season gumboots and raincoats are worn. _____

   _____

5. We get cotton and linen from plants. _____

   _____

IV. Match the following

1. Lehnga-choli	a. Uniform
2. Phiran-salwar	b. Gujarat
3. Angarakha	c. Blocks
4. School	d. Rajasthan
5. Printing	e. Jammu and Kashmir

V. Identify these pictures

1.

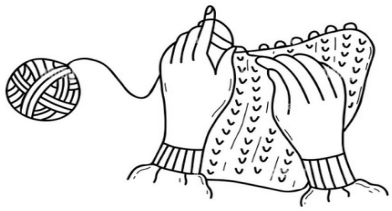

_____

2.

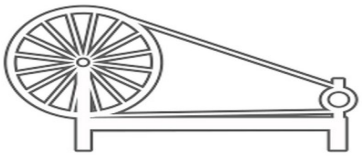

_____

3.

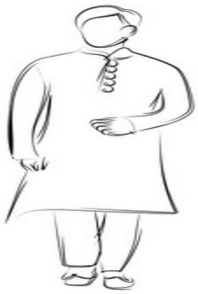

_____

4.

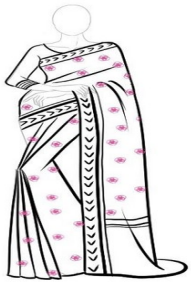

_____

VI. Choose the correct option

a. Both Assertion (A) and Reason (R) are correct and Reason (R) is the correct explanation of Assertion (A).

b. Both Assertion (A) and Reason (R) are correct and Reason (R) is NOT the correct explanation of Assertion (A).

c. Assertion (A) is true, but Reason (R) is false.

d. Assertion (A) is false, but Reason (R) is true.

1. **Assertion (A):** Gandhiji used charkha to revive Indian textile industry.
   Reason (R): Charkha is a hand-operated machine to weave thread.
2. **Assertion (A):** Woollen and silk clothes should either be washed with a mild detergent or should be given for dry cleaning.
   Reason (R): Woollen and silk clothes are protected from pests by keeping neem leaves or naphthalene balls with them.

CamScanner

L-7 Services in the community

I. Fill in the blanks.

1. Any adult of age _____ years and above can stand for election.
2. Services that are provided to the people by the government are called _____ services.
3. In small cities and towns, the development and welfare of people is looked after by _____.
4. Any villager who is _____ years or above in age can vote to elect the members of Gram Panchayat.
5. _____ are the main source of income for the government for providing public services.

II. Choose the correct answer.

1. In Villages Public services are provided by _____.
   (a) Municipal Corporation (b) Gram Panchayat (c) both a and b
2. A Gram Panchayat is elected for a period of _____ years.
   (a) 5 (b) 3 (c) 10
3. Which of the following is the function of Municipal corporation?
   (a) issuing birth certificates (b) Arranging birthday party (c) celebrating festivals
4. A Village with a population of _____ or more has a Gram Panchayat.
   (a) 300 (b) 450 (c) 500
5. In big cities the _____ looks after the welfare and Development work.
   (a) Municipal Committee (b) Municipal Corporation (c) Gram Panchayat

III. Name the following:

1. Head of the Gram Panchayat. _____
2. Something given to charity. _____
3. Head of the Municipal Corporation. _____
4. Elected members of a Gram Panchayat. _____
5. Members of the Municipal Corporation. _____

IV. State whether true or false.

1. Municipal Corporation issues birth and death certificates - _____
2. Sarpanch is the head of Gram Panchayat - _____
   _____
3. Keeping the road clean in a big city is the function of Municipal committee - _____
   _____
4. Gram Panchayat is elected for 9 years - _____
   _____
5. Any villagers who is 18 years or above in age can vote to elect the members of the Gram Panchayat - _____
   _____

L - 19 World of Animals

I) Fill in the blanks.

1) Animals that spent most of their time on trees are called _____.
2) Animals that are found on land are called _____.
3) _____ Is the largest living mammal on land.
4) A young cockroach that develops from the egg is called _____.
5) _____ is the fastest running insect in the world.

CamScanner

II) Name the following.

1) Process of giving birth to offspring of their own kind: _____
2) The male or female parent animal sits on the eggs for a few weeks to keep it warm: _____
3) The breaking of the egg, to let the baby come out: _____
4) The development of an animal from the embryo to an adult: _____
5) An unborn offspring: _____

III)

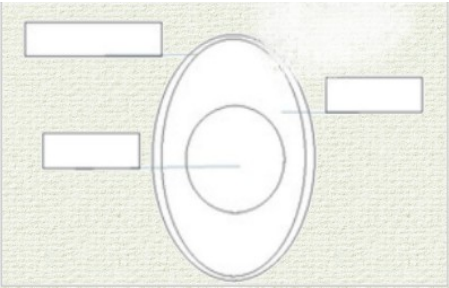

Label the parts of egg:

IV) Give any 2 examples for the following.

1) Arboreal animals: _____, _____
2) Scavengers: _____, _____
3) Terrestrial animals: _____, _____
4) Aerial Animals: _____, _____
5) Amphibians: _____, _____

V) Choose the correct answer.

a) Both Assertion (A) and Reason) are correct and the Reason (R) is the correct explanation of Assertion (A).
b) Both Assertion (A) and Reason(R) are correct and but Reason (R) is NOT the correct explanation of Assertion (A).
c) Assertion (A) is true, but Reason (R) is false.
d) Assertion (A) is false, but Reason (R) is true.

1. Assertion (A): The lifecycle of butterfly shows metamorphosis.
   Reason(R): Adult butterflies have taste buds on their feet.

VI) Match the following:

1) elephant	a) piglet
2) lion	b) kitten
3) pig	c) cub
4) cat	d) lamb
5) sheep	e) calf

VII) Circle the odd one out:

1) tiger, lion, rabbit, leopard
2) sparrow, hen, parrot, pigeon
3) frog, crocodile, snake, cat
4) yolk, albumen, larva, embryo

CamScanner

L-24 Gifts of Nature

I. Put a tick on the correct option.

1. It is a natural resource
   a) Trees b) bridges c) buildings
2. It is not a renewable resource
   a) Wind b) sunlight c) fossil fuels
3. Part of the earth covered with water
   a) three-fourth b) one-half c) one-fourth
4. It is a cause of water pollution
   a) cooking food b) growing trees c) industrialization
5. _____ is the main source of freshwater on Earth.
   a) Ice caps b) Rain c) Tubewells

II.

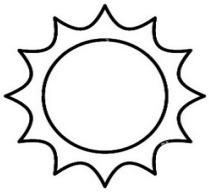

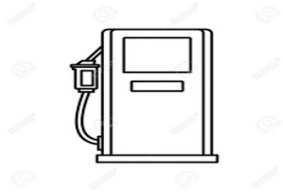

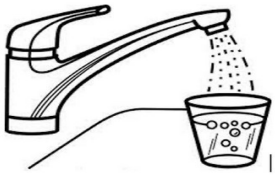

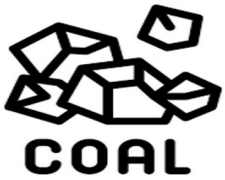

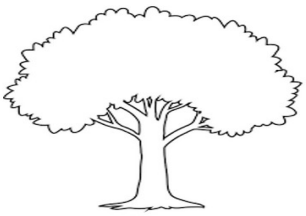

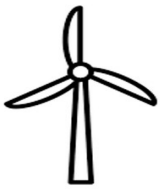

Mark these resources as R for renewable and NR for non renewable

III. Give one word for the following.

1. Extraction of non-renewable resources by digging deep into the earth _____
2. Fuels formed from dead remains of plants and animals _____
3. Resources available in limited quantity _____
4. Removal of top layer of soil by natural agents _____
5. Exhausting or reducing in amount _____

IV. Match the following:

1. Handpumps	refill or restock
2. Saline	wood pulp
3. Metals	underground water
4. Replenish	salty
5. Paper	Iron and copper

V) Choose the correct option:

a) Both Assertion (A) and Reason (R)are correct and Reason (R) is the correct explanation of assertion(A)
b) Both Assertion (A) and Reason(R) are correct but Reason (R) is not the correct explanation of Assertion (A)
c) Assertion (A) is true but Reason (R) is false
d) Assertion (A) is false but Reason (R) is true

1. **Assertion (A):** Soil is a vital part of the natural environment and must be conserved.
   Reason (R): Soil takes many years to form.

CamScanner